THE VILLAGE
INTERNATIONAL SCHOOL
"We Nurture Dreams"

Class: 5 Subject: MATHS

Worksheet No:……. Ch- 5 - 3 D shapes &patterns

1)

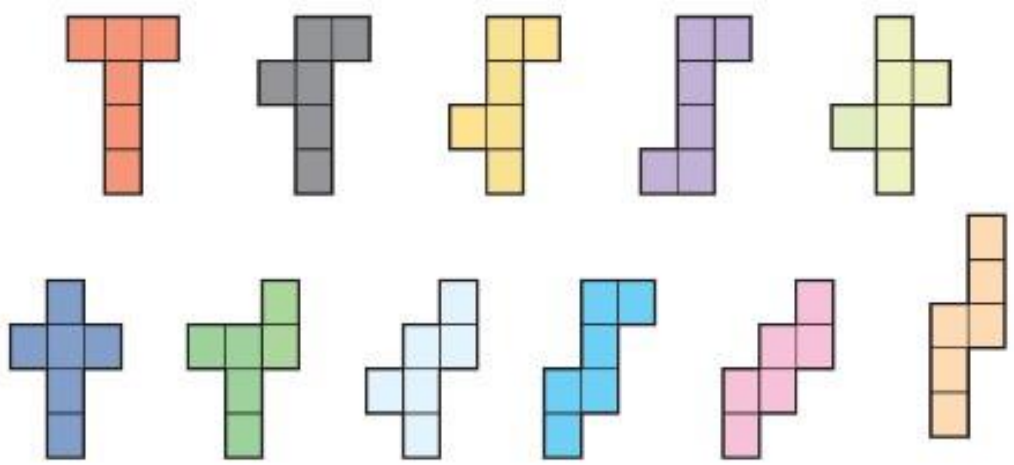

Copy down the following Nets of cubical boxes

****

THE VILLAGE
INTERNATIONAL SCHOOL
"We Nurture Dreams"

Class: 5 Subject: MATHS

Worksheet No:……. Ch- 5 - 3 D shapes &patterns

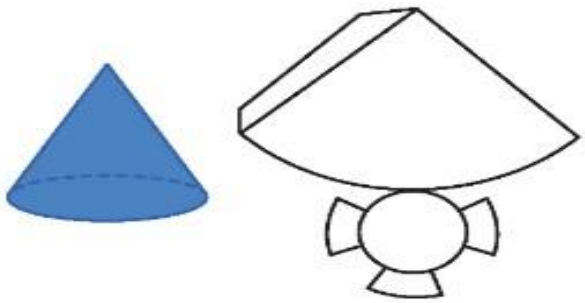

Copy down the following nets :

THE VILLAGE
INTERNATIONAL SCHOOL
"We Nurture Dreams"

Class: 5 Subject: MATHS

Worksheet No:……. Ch- 5 - 3 D shapes &patterns

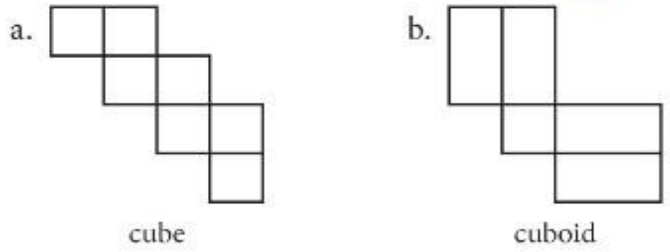

Find the error in each net for a closed object.

a) ……

b)……

THE VILLAGE
INTERNATIONAL SCHOOL
"We Nurture Dreams"

Class: 5 Subject: MATHS

Worksheet No:……. Ch- 5 - 3 D shapes &patterns

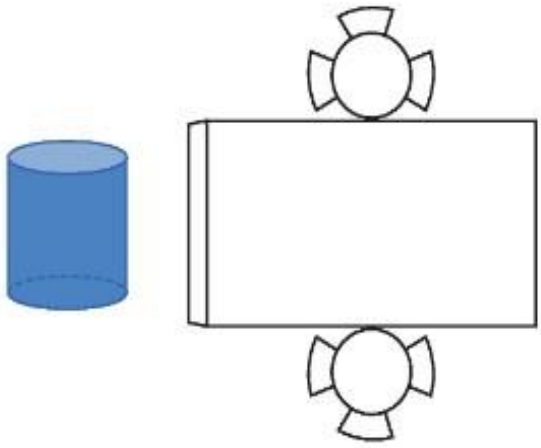

THE VILLAGE
INTERNATIONAL SCHOOL
"We Nurture Dreams"

Class: 5 Subject: MATHS

Ch- -6 Factors and multiples

Name: ..... Date:

1) Find out the first five multiples of a) 15 b)100

2)

Write the first three common multiples of each pair of numbers.

1. 2 and 3 _____ 2. 3 and 4 _____

3. 10 and 15 _____ 4. 7 and 8 _____

****

THE VILLAGE
INTERNATIONAL SCHOOL
"We Nurture Dreams"

Class: 5 Subject: MATHS

Ch- -6 Factors and multiples

Name: ..... Date:

1)Write down the factors of a) 64 b) 89

2) Write down the factors of the following pair of numbers:

a) 56,16 b) 100,25 c) 63,49

3)

Find the common factors of each pair of numbers.

1. 9, 18 _____

2. 32, 12 _____

3. 40, 15 _____

THE VILLAGE
INTERNATIONAL SCHOOL
"We Nurture Dreams"

Class: 5 Subject: MATHS

Ch- -6 Factors and multiples

Name: ..... Date:

Complete the factor tree.

1.

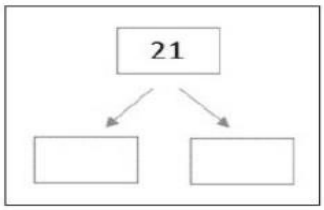

2.

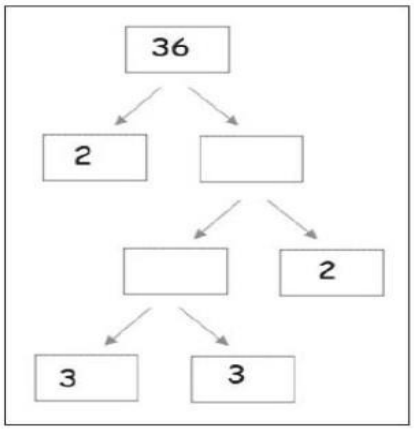

THE VILLAGE
INTERNATIONAL SCHOOL
"We Nurture Dreams"

Class: 5 Subject: MATHS

Ch- -6 Factors and multiples

Name: ..... Date:

1)Kanchana walks 30 steps a minute and madhavi walks 40 steps in a minute .If they are walking at the same time ,after how many minutes will they meet?

2)Mohan cleans the garden every second day.He collects the fruits and vegetables from his garden every third day.When will he do both after the first time, if both starts at the same time?